Instant Download PDF And VCE 100% Passing Guarantee 100% Money Back Guarantee

Exam : **ICDL-Excel**

Title : The ICDL L4 excel exam

Version : DEMO

www.Pass4itSure.com

Get Latest & Actual IT Exam Dumps with VCE and PDF from Pass4itSure.
https://www.Pass4itSure.com

1. Which one of the following formulas would be appropriate to calculate the monthly surplus for September in this worksheet?

	A	B	C	D
1	My Budget			
2		Sep	Oct	Nov
3	Allowance	80	80	80
4	Part time work	240	250	270
5	Total income	320	330	350
6				
7	Clothes	40	65	25
8	Books	115	35	15
9	Travel	40	50	55
10	Entertainment	100	180	195
11	Total expenditure	295	330	290
12				
13	Monthly Surplus			

الفائض

A. =B5+B11

B. =SUM(B5:D5)-SUM(B11:D11)

C. = B5-B11

D. =AVERAGE(B5:D5)-AVERAGE(B11:D11)

Answer: C

2. If the Enter key was pressed to accept the formula in cell B9, which of the following would be the result:

SUM =MAXIMUM(B2:B8)

	A	B	C
1		Millimetres per day	
2	Monday	4	
3	Tuesday	4.8	
4	Wednesday	2.1	
5	Thursday	1.6	
6	Friday	9.3	
7	Saturday	7.2	
8	Sunday	4.2	
9	Maximum Rainfall	=MAXIMUM(B2:B8)	

A. A #REF! error message

B. 9.3

C. A #VALUE error message

D. A #NAME? Error message

Pass4itSure.com

Answer: D

3. Which formula entered into C3 would calculate the Total Cost of Barrels for the Oil Deco company and if copied down would automatically calculate the Total Cost for all the other customers.

C3 =

	A	B	C
1	Cost per Barrel:		45.00
2	Customer	Barrels	Total Cost
3	Oil Deco	2,400	
4	Midland Oil	4,230	
5	Trexo Oil	6,060	
6	O.I.L. Co.	7,890	

A. =B3*C1

B. =B3*$C$1

C. =$B$3*$C$1

D. =$B$3*C1

Answer: B

4. Which formula entered into B5 will calculate the total cost of a Colonial style chair (including delivery) and if copied to C5 will perform a similar calculation for the Metro style chair?

Microsoft Excel - Furniture Prices.xls

	A	B	C	D
1	Details	Colonial	Metro	Cottage
2	Chair	138.00	156.00	125.00
3	Loose cover	47.00	52.00	38.00
4	Cushion	28.00	23.00	19.00
5	Total incl delivery	231.00		
6				
7				
8	Total Delivery Charge	18.00		

A. SUM($B$2:$B$4)+B8

B. =SUM(B2:B4)+$B$8

C. =SUM(B2:B5)+$B$8

D. =SUM(C2:C4)+$C$8

Answer: B

5.

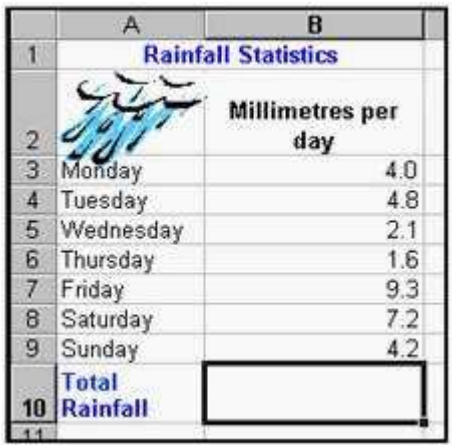

Which formula entered into B10 would find the total amount of rainfall that in the seven days?

www.Pass4itSure.com

	A	B
1	Rainfall Statistics	
2		Millimetres per day
3	Monday	4.0
4	Tuesday	4.8
5	Wednesday	2.1
6	Thursday	1.6
7	Friday	9.3
8	Saturday	7.2
9	Sunday	4.2
10	Total Rainfall	

A. =SUMB3:B9

B. =SUM(B3:B9)

C. =(SUM)B3:B9

D. SUM=(B3:B9)

Answer: B

6.

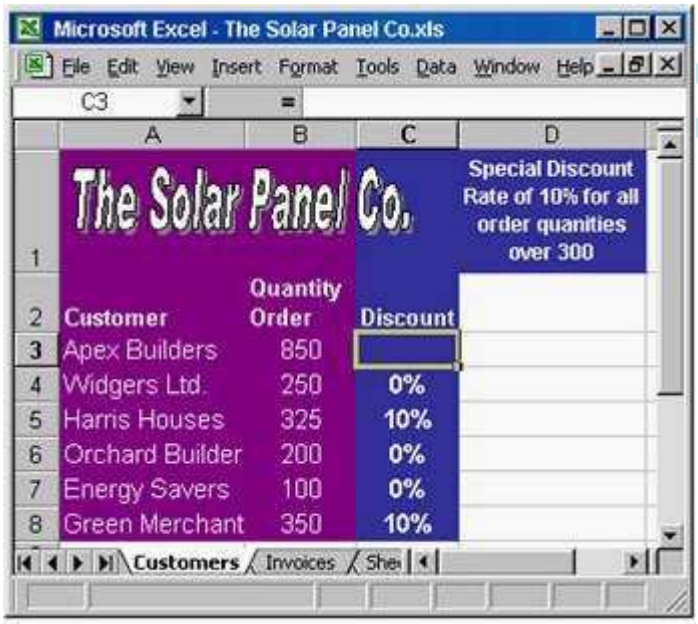

Which formula would display 10% in cell C3 if the customer order quantity is over 300, and 0% if not.

A. =IF(C3>300,10%,0%)

B. =IF (B3>300, 10%, 0%)

C. =IF (B3>300, 0%, 10%)

D. =IF (B3<300, 10%, 0%)

Answer: B

7.

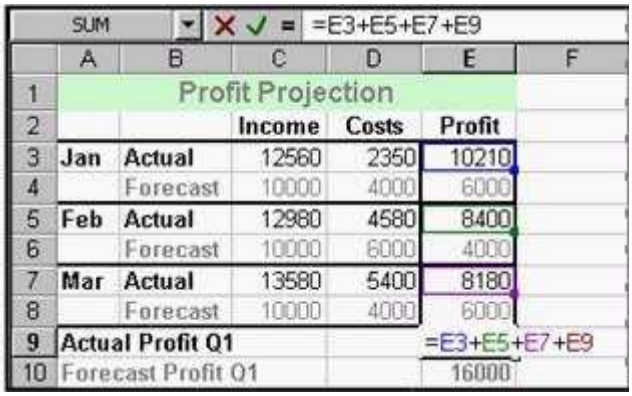

If the Enter key was pressed to accept the formula in cell E9, which of the following would be the result:

A. A #REF! error message.

B. A #VALUE! error message.

C. A #NAME! error message.

D. A Circular Reference error message

Answer: D

8.

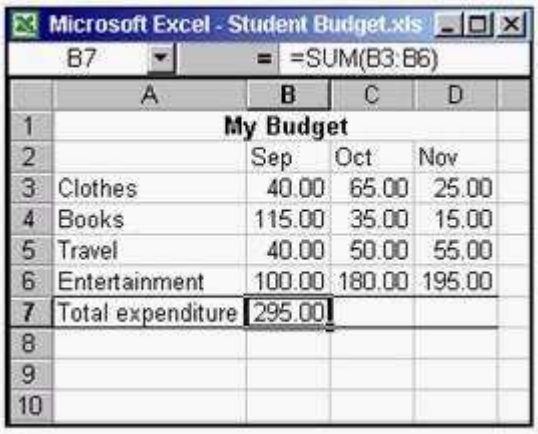

If row 4 is deleted, which formula will then be in cell B6?

A. =SUM(B3:B6)

B. =SUM(B3:B5)

C. =B3+B4+B5

D. =SUM(B3:B7)

Answer: B

9. Which formula entered into E2 would calculate the total cost (including delivery) of a Barbados garden suite and, if copied down, would automatically calculate the total cost for the other two garden suites.

www.Pass4itSure.com

Microsoft Excel - Garden Furniture.xls

	A	B	C	D	E
1		Table	Chairs (X4)	Sunshade	Total inc delivery
2	Barbados	99.00	160.00	48.00	357.00
3	Miami	89.00	180.00	53.00	
4	Cote d'Azure	110.00	240.00	70.00	
5					
6	**Delivery Cost**	50.00			

A. =SUM(B2:D2)+$B$6

B. =SUM(B3:D3)+$B$6

C. =SUM($B$2:$D$2)+B6

D. =SUM(B2:B42)+$B$6

Answer: A

10. Which formula entered into C12 would calculate the number of recorded rainfall readings taken over the 3 weeks?

	A	B	C	D
1	**Rainfall Statistics**			
2	*Units per day*			
3		**Week 1**	**Week 2**	**Week 3**
4	Mon	4	0.8	2.3
5	Tue	4.8	2.3	
6	Wed		6.5	
7	Thu	1.6		0.15
8	Fri	9.3		2.5
9	Sat	7.2	0.2	2.4
10	Sun	4.2	1.2	2.8
11				
12	**Recorded readings:**		16	

A. =NUMBER(B4:D10)

B. =COUNT(B4:B10)+(C4:C10)+(D4:D10)

C. =COUNT(B4:D10)

D. =NUM(B4:D10)

Answer: C

11.

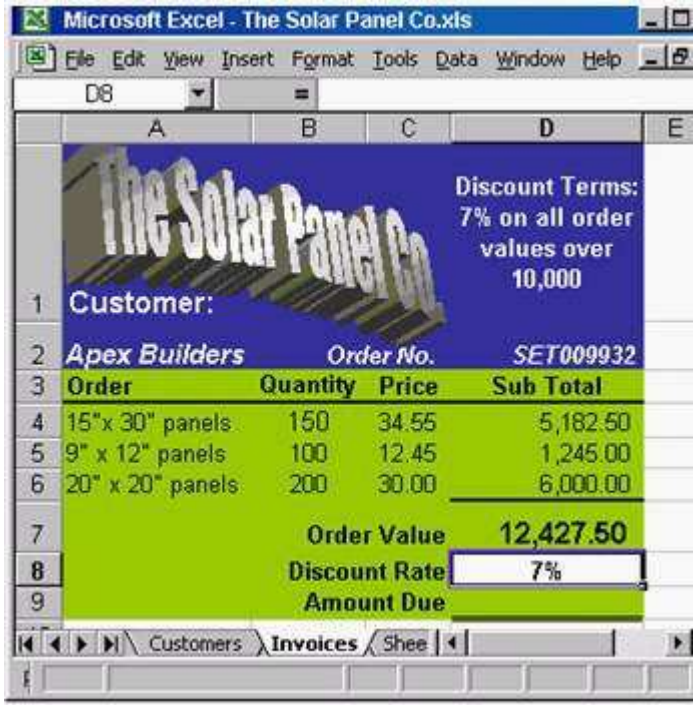

Which formula would display 7% in cell D8 if the customers order value is over 10,000 and would display 0% if not.

www.Pass4itSure.com

A. =IF (D7=10,000,7%,0%)

B. =IF (D8>10000,7%,0%)

C. =IF (D7>10000,7%,0%)

D. =IF(D7<10000, 7%, 0%)

Answer: C

12.

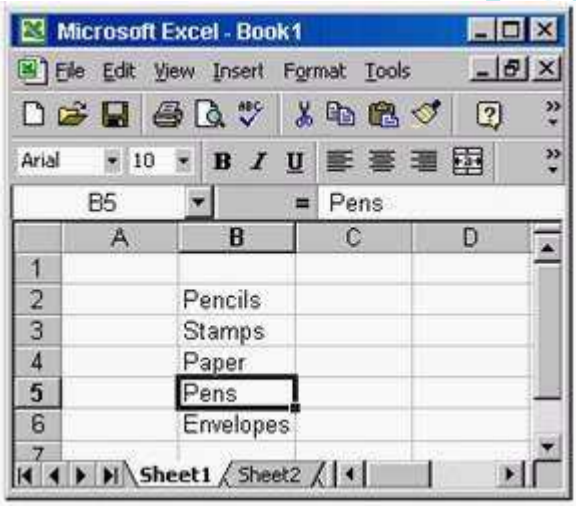

Dragging the fill handle up to cell B3 will fill B3 with:

A. Envelopes

B. Pens C.

Paper D.

Stamps

Answer: B

Pass4itSure.com

13. Which TWO of the following would calculate the amount left to spend for March?

	A	B	C	D
1		Personal Budget		
2		Jan	Feb	Mar
3	**Expenses**			
4	Rent	400	400	400
5	Bills	85	60	49
6	Food	120	120	120
7	Travel	0	32	230
8	Total	605	612	799
9	**Income**			
10	Salary	1,820	1,820	1,820
11	Bonus	53	60	202
12	Total	1,873	1,880	2,022
13	To Spend!			

A. =D12-D8

B. =SUM(D4:D7)-SUM(D10:D11)

C. =(D10:D11)-(D4:D7)

D. =SUM(D10:D11)-SUM(D4:D7)

Answer: AD

14. If the formula in B7 is copied to cell D7, which formula will display in the formula bar when D7 is selected?

Expenses Claim.xls

B7 = =SUM(B3:B5)-B6

	A	B	C	D
1		Expenses		
2		Sep 11th	Oct 17th	Nov 4th
3	Meals	35.00	43.00	27.00
4	Hotel	55.00	49.00	54.00
5	Mileage	93.00	108.00	75.00
6	Cash from Petty cash	100.00	150.00	100.00
7	Amount due	83.00		

A. =SUM(B3:B5)-B6

B. =SUM(C3:C5)-C6

C. =SUM(D3:D5)-B6

D. =SUM(D3:D5)-D6

Answer: D

15. Which formula entered into B10 would find the heaviest rainfall in the seven days?

www.Pass4itSure.com

	A	B	C
1	Rainfall Statistics		
2		Millimetres per day	
3	Monday	4	
4	Tuesday	4.8	
5	Wednesday	2.1	
6	Thursday	1.6	
7	Friday	9.3	
8	Saturday	7.2	
9	Sunday	4.2	
10	Maximum Rainfall		
11			

A. =MAXIMUM(B3:B9)

B. (MAX B3:B9)

C. =MAXIMUM(B3:B10)

D. =MAX(B3:B9)

Answer: D

16. If the Enter key was pressed to accept the formula in cell E8, what would appear in the cell?

SUM | =B8-D8

	A	B	C	D	E
1	Profit Projection				
2			Income	Costs	Profit
3	Jan	Actual	12560	2350	10210
4		Forecast	10000	4000	6000
5	Feb	Actual	12980	4580	8400
6		Forecast	10000	6000	4000
7	Mar	Actual	13580	5400	8180
8		Forecast	10000	4000	=B8-D8

A. #REF!

B. 6,000

C. #VALUE!

D. #NAME!

Answer: C

17.

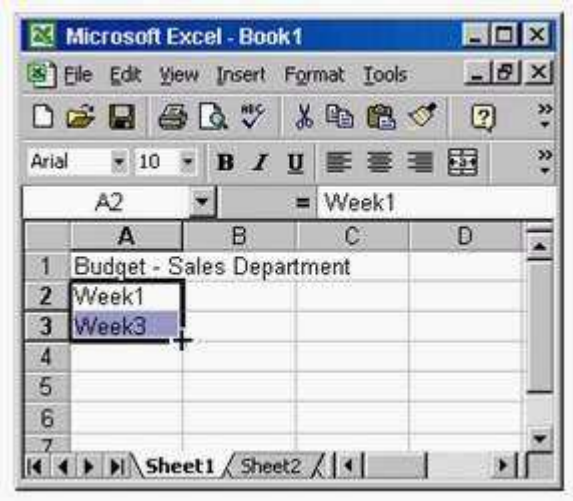

Dragging the fill handle down to cell A5 will fill A5 with:

www.Pass4itSure.com

A. Week 3

B. Week 4

C. Week 5

D. Week 7

Answer: D

18.

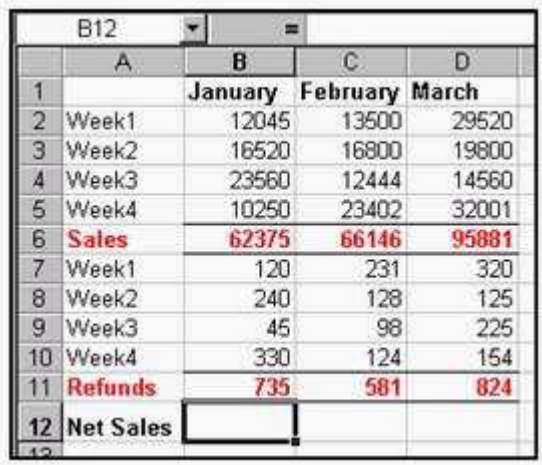

Which of the following formulas would calculate the Net Sales for January in this worksheet?

B12	=		
	A	B	C	D
1		January	February	March
2	Week1	12045	13500	29520
3	Week2	16520	16800	19800
4	Week3	23560	12444	14560
5	Week4	10250	23402	32001
6	Sales	62375	66146	95881
7	Week1	120	231	320
8	Week2	240	128	125
9	Week3	45	98	225
10	Week4	330	124	154
11	Refunds	735	581	824
12	Net Sales			

A. =SUM(B2:B11)

B. =B6 + B11

C. =B6 - B11

D. =SUM(B6:D6)-SUM(B11:D11)

Answer: C

19. Which one of these combinations is used to indicate that cell C1 has an absolute reference?

A. ?C?1

B. #C#1

C. c1

www.Pass4itSure.com

D. /C/1

Answer: C

20.

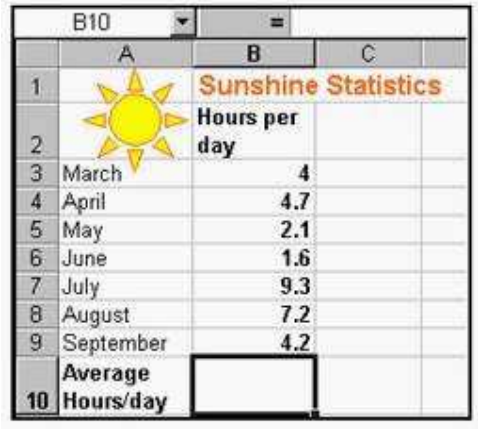

Which formula entered into B10 would find the average amount of sunshie for March to September?

	A	B	C
1		Sunshine Statistics	
2		Hours per day	
3	March	4	
4	April	4.7	
5	May	2.1	
6	June	1.6	
7	July	9.3	
8	August	7.2	
9	September	4.2	
10	Average Hours/day		

A. AVERAGE=B4

B. (AVG)B3:B9

C. AVERAGE(B3:B9)

D. AVG(B3:B9)

Answer: C

www.Pass4itSure.com

Trying our product !

★ **100%** Guaranteed Success

★ **100%** Money Back Guarantee

★ **365 Days** Free Update

★ **Instant Download** After Purchase

★ **24x7** Customer Support

★ Average **99.9%** Success Rate

★ More than **69,000** Satisfied Customers Worldwide

★ Multi-Platform capabilities - **Windows, Mac, Android, iPhone, iPod, iPad, Kindle**

Need Help

Please provide as much detail as possible so we can best assist you.
To update a previously submitted ticket:

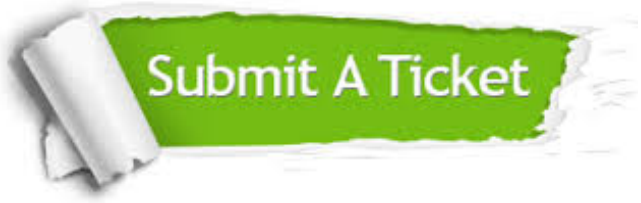

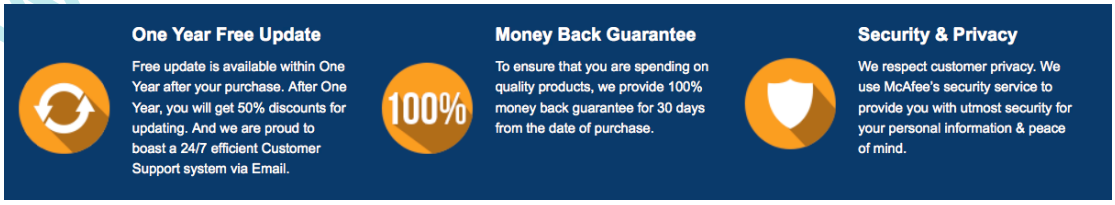

Guarantee & Policy | Privacy & Policy | Terms & Conditions

Any charges made through this site will appear as Global Simulators Limited.
All trademarks are the property of their respective owners.

Copyright © 2004-2014, All Rights Reserved.