OG0-021 Q&As

ArchiMate 2 Part 1 Examination

Pass The Open Group OG0-021 Exam with 100% Guarantee

Free Download Real Questions & Answers **PDF** and **VCE** file from:

https://www.pass4itsure.com/OG0-021.html

100% Passing Guarantee
100% Money Back Assurance

Following Questions and Answers are all new published by The Open Group Official Exam Center

Instant Download After Purchase
100% Money Back Guarantee
365 Days Free Update
800,000+ Satisfied Customers

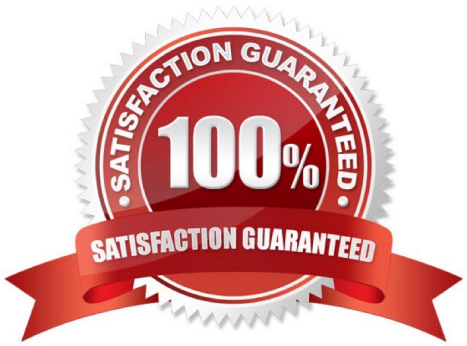

QUESTION 1

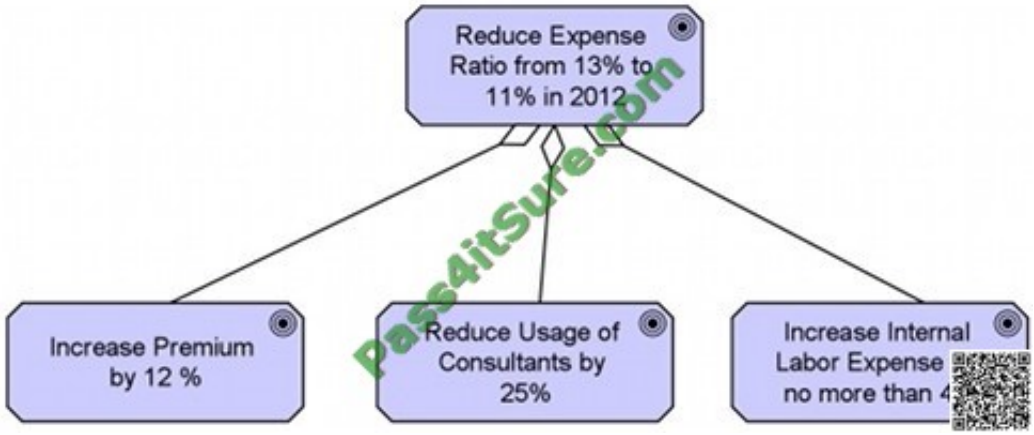

Consider the following diagram:

Which answer most accurately interprets what the diagram indicates about the goal "Reduce Expense Ratio from 13% to 11% in 2012"?

A. The goal is decomposed into three other goals

B. The goal is similar to the three other goals

C. The goal must be achieved before any of the other three goals is achieved

D. The goal will be achieved if at least one of the other three goals is achieved in 2012

Correct Answer: A

QUESTION 2

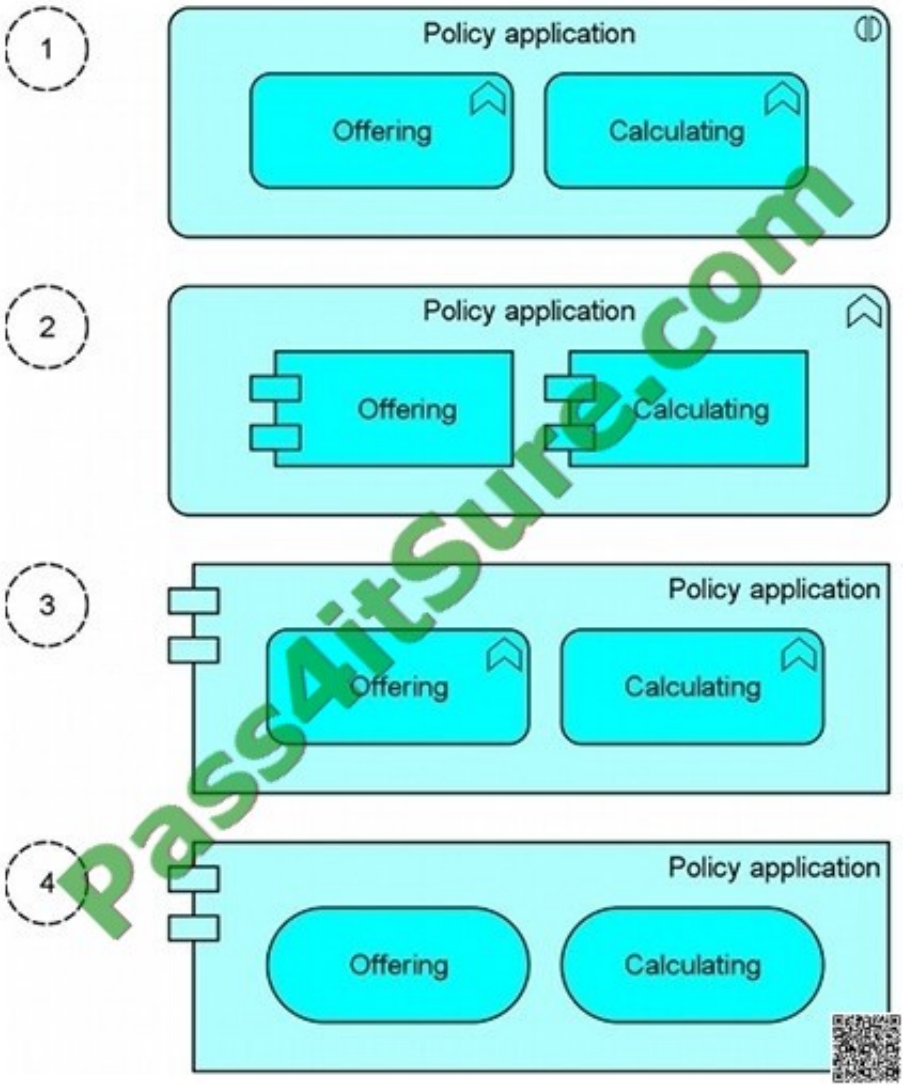

Consider the following four diagrams:

Which diagram depicts a "Policy application" as an application component with the two application functions "Offering" and "Calculating"?

A. Diagram 1

B. Diagram 2

C. Diagram 3

D. Diagram 4

Correct Answer: C

QUESTION 3

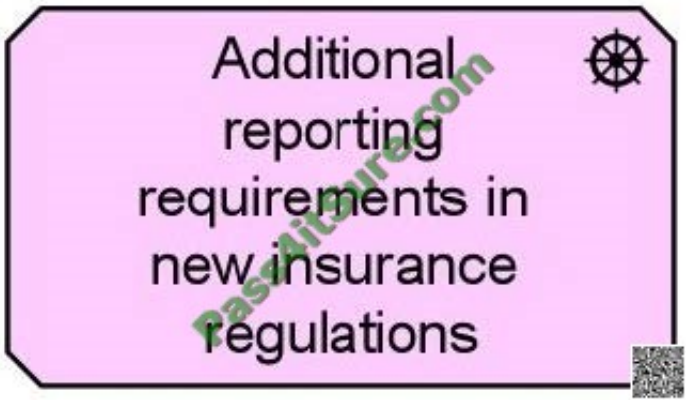

Consider the following symbol, which represents information about a transformation project at ArchiSurance involving systems and business processes:

Which of the following statements correctly expresses the meaning of the symbol?

A. The ArchiSurance legal department has determined the impact of the new regulations

B. The project must satisfy requirements for additional reporting

C. The additional reporting requirements in new insurance regulations are driving change at ArchiSurance

D. The project\\'s systems must be flexible enough to accommodate any future changes in reporting requirements

Correct Answer: C

QUESTION 4

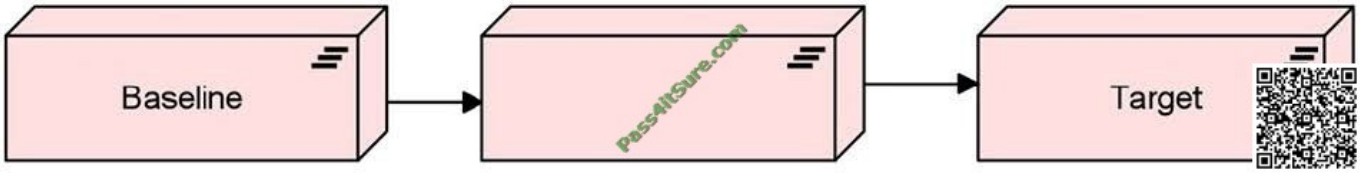

Consider the following diagram, which represents a migration from a Baseline to a Target Architecture:

Which of the following answers best interprets the unlabeled symbol in the middle of the diagram?

A. It represents a relatively stable intermediate state during the migration from the Baseline to the Target Architectures

B. It represents a project that progresses the architecture from Baseline to Target

C. It represents the deliverables necessary to transform the architecture from Baseline to Target

D. It represents a conceptual point of transition between the two architectures, but one that is unlikely to exist in reality for more than an instant

Correct Answer: A

QUESTION 5

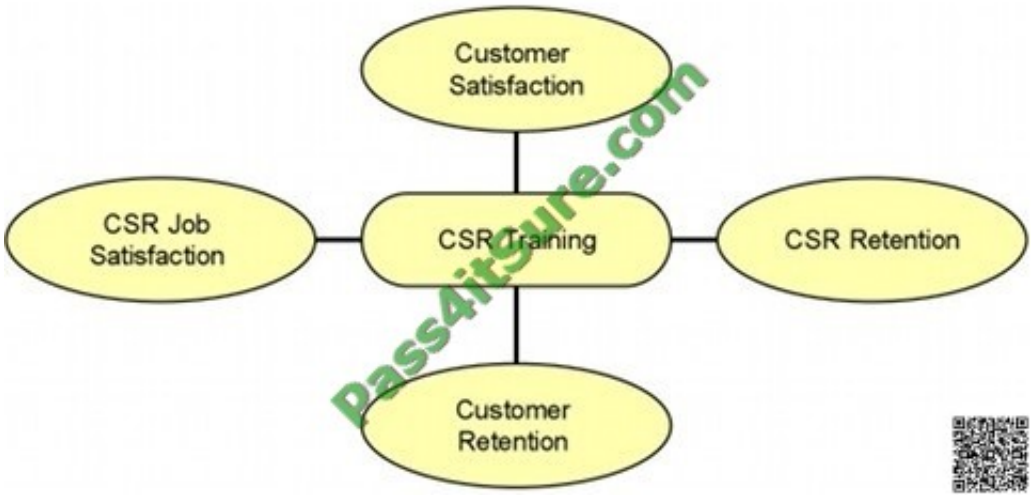

Consider the following diagram, in which CSR stands for Customer Service Representative:

Which of the following statements is expressed by the diagram?

A. CSR Training has four key modules, each focusing on a different topic

B. The CSR Training business service is valuable in four different ways

C. CSR Training is a basic service, upon which four sub-services depend

D. CSR Training accesses four different types of information

Correct Answer: B

Latest OG0-021 Dumps OG0-021 Study Guide OG0-021 Exam Questions

To Read the Whole Q&As, please purchase the Complete Version from Our website.

Try our product !

100% Guaranteed Success
100% Money Back Guarantee
365 Days Free Update
Instant Download After Purchase
24x7 Customer Support
Average 99.9% Success Rate
More than 800,000 Satisfied Customers Worldwide
Multi-Platform capabilities - Windows, Mac, Android, iPhone, iPod, iPad, Kindle

We provide exam PDF and VCE of Cisco, Microsoft, IBM, CompTIA, Oracle and other IT Certifications.
You can view Vendor list of All Certification Exams offered:

https://www.pass4itsure.com/allproducts

Need Help

Please provide as much detail as possible so we can best assist you.

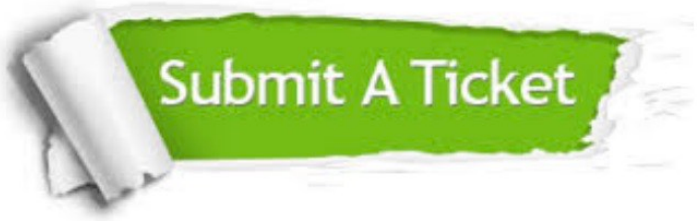

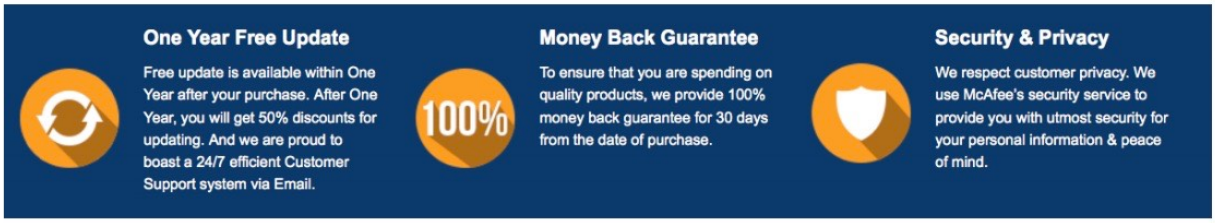

To update a previously submitted ticket:

Any charges made through this site will appear as Global Simulators Limited.
All trademarks are the property of their respective owners.
Copyright © pass4itsure, All Rights Reserved.