OG0-021 Q&As

ArchiMate 2 Part 1 Examination

Pass The Open Group OG0-021 Exam with 100% Guarantee

Free Download Real Questions & Answers **PDF** and **VCE** file from:

https://www.pass4itsure.com/OG0-021.html

100% Passing Guarantee
100% Money Back Assurance

Following Questions and Answers are all new published by The Open Group Official Exam Center

Instant Download After Purchase
100% Money Back Guarantee
365 Days Free Update
800,000+ Satisfied Customers

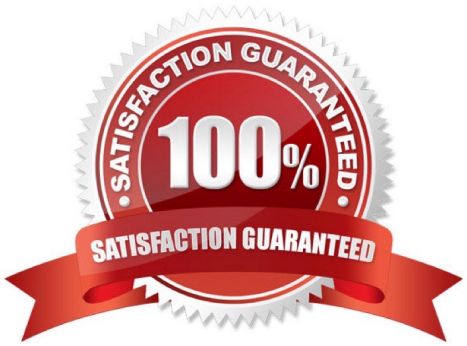

QUESTION 1

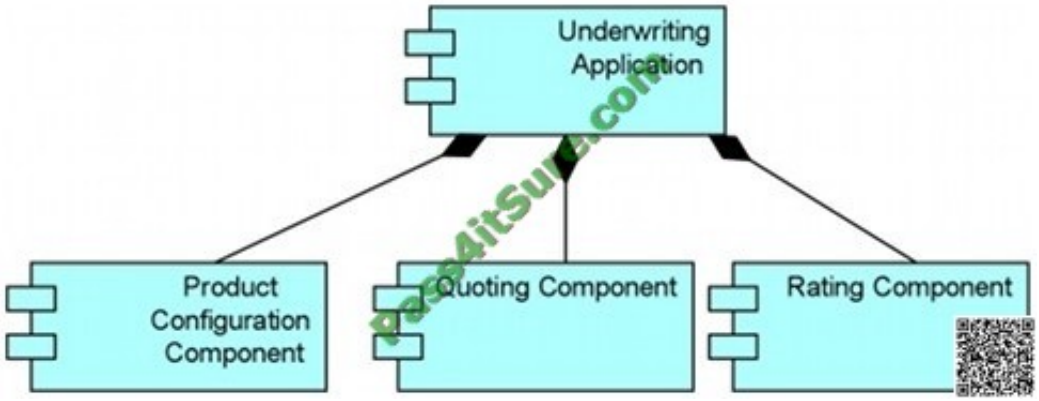

Consider the following diagram:

What does the diagram express about the structure of the Underwriting Application?

A. The Underwriting Application groups together a number of modules that are either free- standing or part of other applications

B. The Underwriting Application is composed of three application components

C. The Underwriting Application invokes three other modules

D. The Underwriting Application performs three functions

Correct Answer: B

QUESTION 2

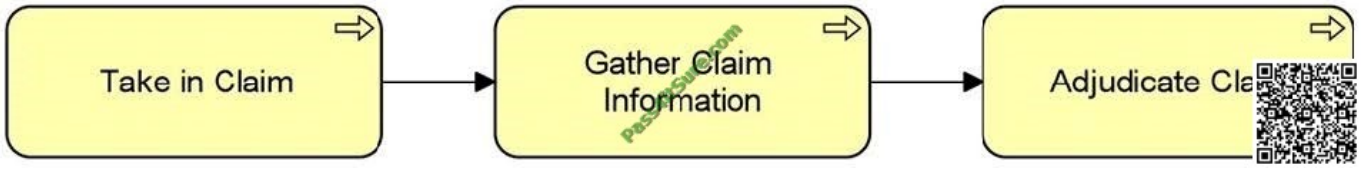

Consider the following diagram:

What does the diagram express about the relationship between the three processes?

A. Take in Claim passes information to Gather Claim Information, and Gather Claim Information passes information to Adjudicate Claim

B. Take in Claim triggers Gather Claim Information, and Gather Claim Information triggers Adjudicate Claim

C. Take in Claim is used by Gather Claim Information, and Gather Claim Information is used by Adjudicate Claim

D. The three processes may execute in parallel, although they don\\'t have to

Correct Answer: B

QUESTION 3

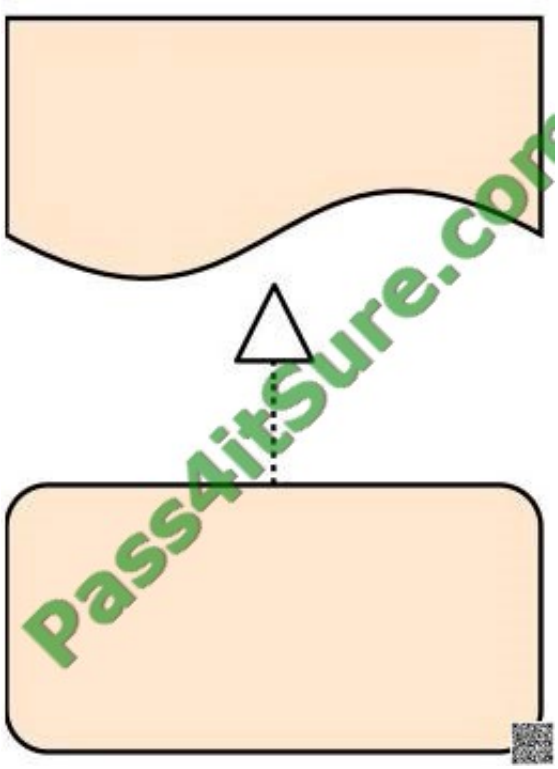

Consider the following diagram: Which of the following best describes what this diagram represents?

A. A work package that realizes a deliverable

B. A business process that realizes a representation

C. A work package that realizes a gap

D. A plateau that realizes a gap

Correct Answer: A

QUESTION 4

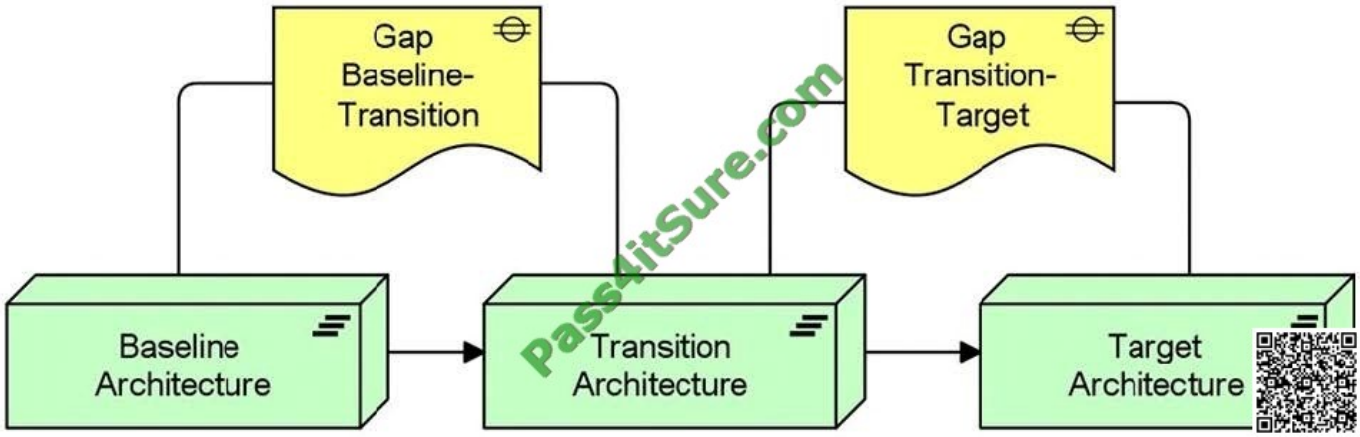

The following diagram shows an example of the use of the Migration viewpoint:

Which of the following best describes a reason for using this viewpoint?

A. To model the management of architecture change

B. To help determine the priorities of implementation projects

C. To relate programs and projects to the parts of the architecture that they implement

D. To help in planning the transition from the current architecture to a desired future architecture

Correct Answer: D

QUESTION 5

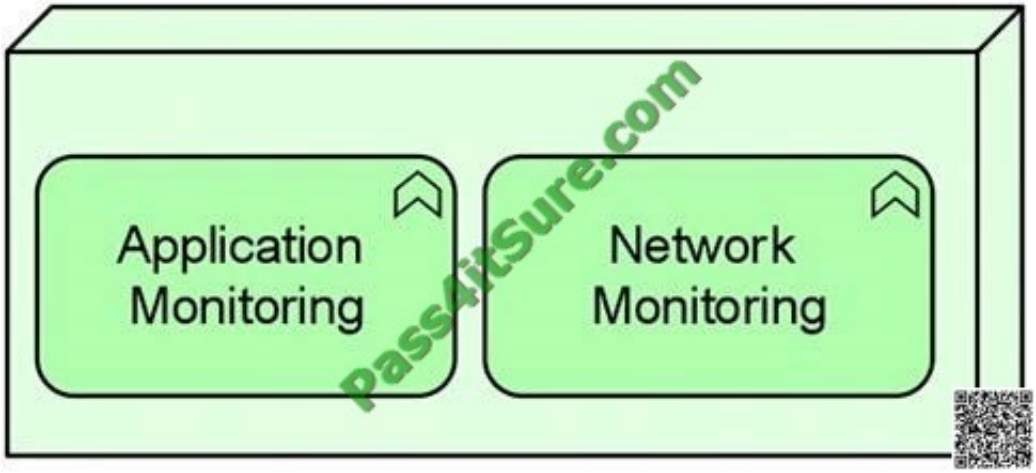

Consider the following diagram:

Which of the following best describes what this diagram represents?

A. A node with two system software environments. One performs Application Monitoring, the other Network Monitoring

B. A node that performs two functions: Application Monitoring and Network Monitoring

C. A node that processes two types of data, pertaining respectively to Application Monitoring and Network Monitoring

D. A node with application components. One performs Application Monitoring, the other Network Monitoring

Correct Answer: B

OG0-021 PDF Dumps OG0-021 VCE Dumps OG0-021 Exam Questions

To Read the Whole Q&As, please purchase the Complete Version from Our website.

Try our product !

100% Guaranteed Success
100% Money Back Guarantee
365 Days Free Update
Instant Download After Purchase
24x7 Customer Support
Average 99.9% Success Rate
More than 800,000 Satisfied Customers Worldwide
Multi-Platform capabilities - Windows, Mac, Android, iPhone, iPod, iPad, Kindle

We provide exam PDF and VCE of Cisco, Microsoft, IBM, CompTIA, Oracle and other IT Certifications.
You can view Vendor list of All Certification Exams offered:

https://www.pass4itsure.com/allproducts

Need Help

Please provide as much detail as possible so we can best assist you.

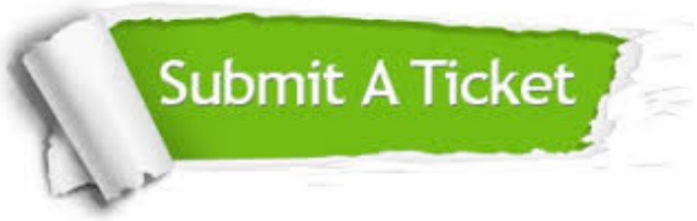

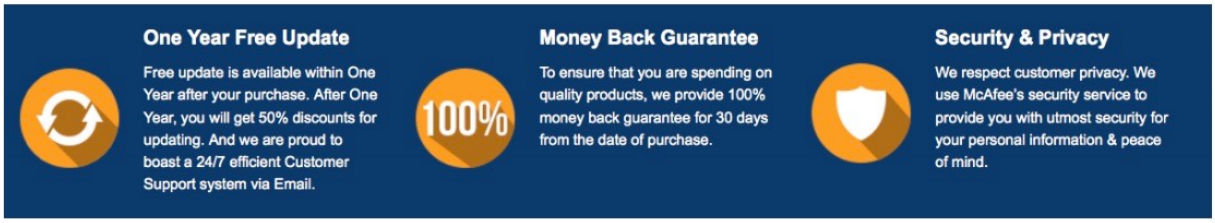

To update a previously submitted ticket:

Any charges made through this site will appear as Global Simulators Limited.
All trademarks are the property of their respective owners.
Copyright © pass4itsure, All Rights Reserved.