OG0-021 Q&As

ArchiMate 2 Part 1 Examination

Pass The Open Group OG0-021 Exam with 100% Guarantee

Free Download Real Questions & Answers **PDF** and **VCE** file from:

https://www.pass4itsure.com/OG0-021.html

100% Passing Guarantee
100% Money Back Assurance

Following Questions and Answers are all new published by The Open Group Official Exam Center

Instant Download After Purchase
100% Money Back Guarantee
365 Days Free Update
800,000+ Satisfied Customers

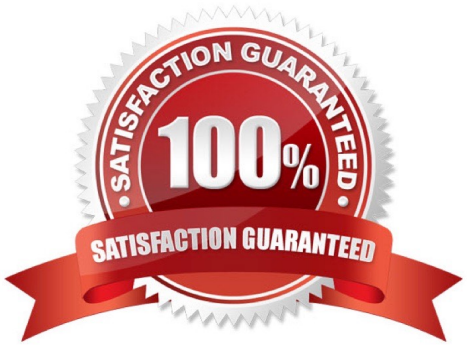

QUESTION 1

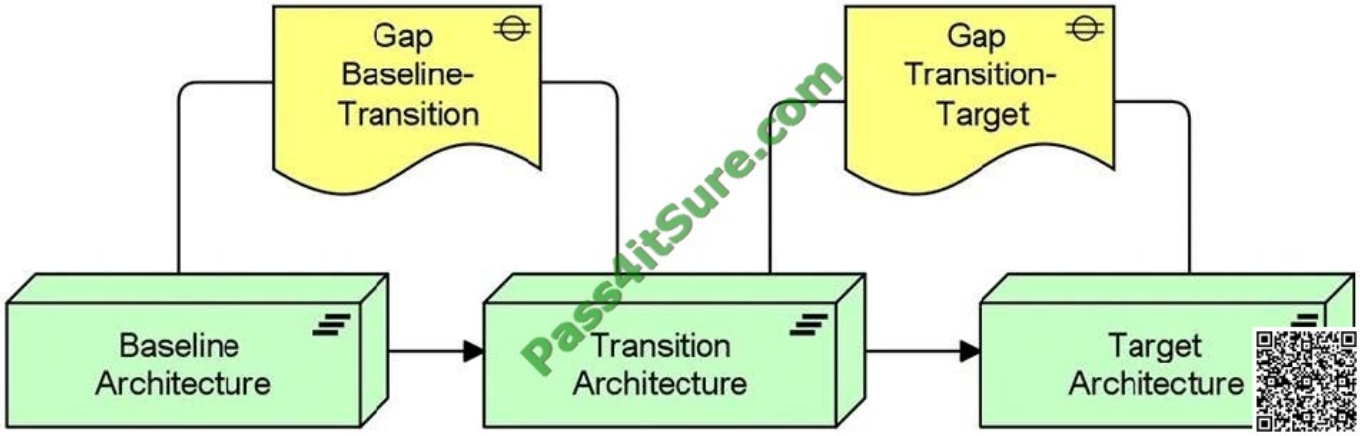

The following diagram shows an example of the use of the Migration viewpoint:

Which of the following best describes a reason for using this viewpoint?

A. To model the management of architecture change

B. To help determine the priorities of implementation projects

C. To relate programs and projects to the parts of the architecture that they implement

D. To help in planning the transition from the current architecture to a desired future architecture

Correct Answer: D

QUESTION 2

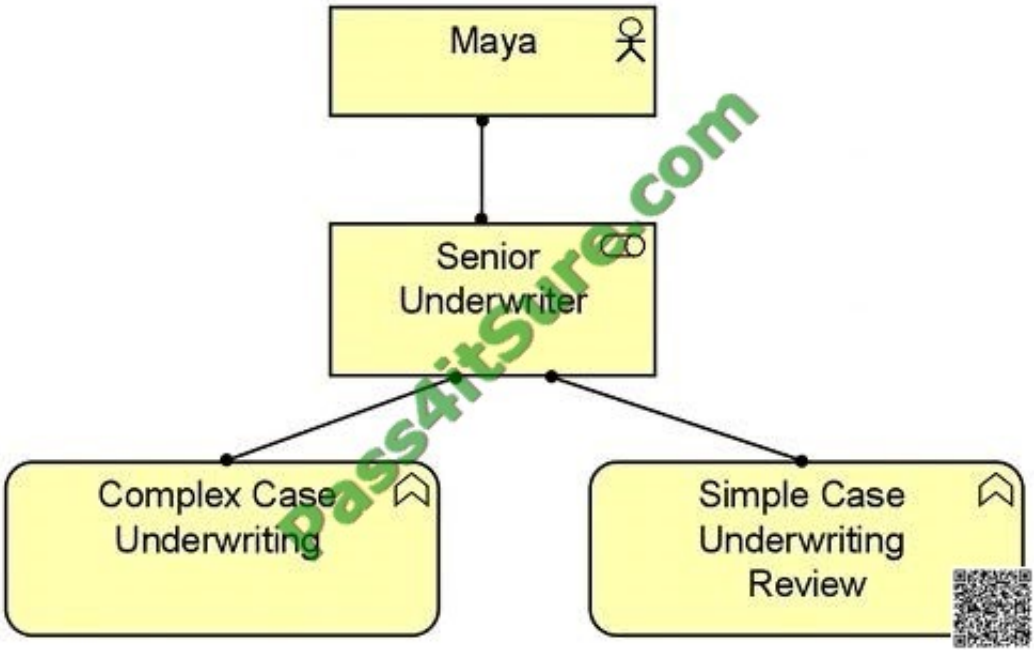

Maya has been working for ArchiSurance for five years. The following diagram describes her responsibilities: Which of the following answers best interprets the diagram?

A. Maya works with the Senior Underwriter who works directly on complex cases and reviews simple cases

B. Maya supervises a Senior Underwriter who works directly on complex cases and reviews simple cases

C. In her Senior Underwriter role, Maya supervises separate teams that work directly on complex cases and review simple ones

D. In her Senior Underwriter role, Maya works directly on complex cases and reviews simple cases

Correct Answer: D

QUESTION 3

Which of the following best describes how ArchiMate core elements can be related to motivation elements?

A. Core elements realize requirements and, indirectly, principles and goals

B. Core elements can be assigned to motivation elements

C. Core elements influence requirements, constraints, principles and goals

D. Core elements realize drivers and, indirectly, requirements, constraints, principles and goals

Correct Answer: A

QUESTION 4

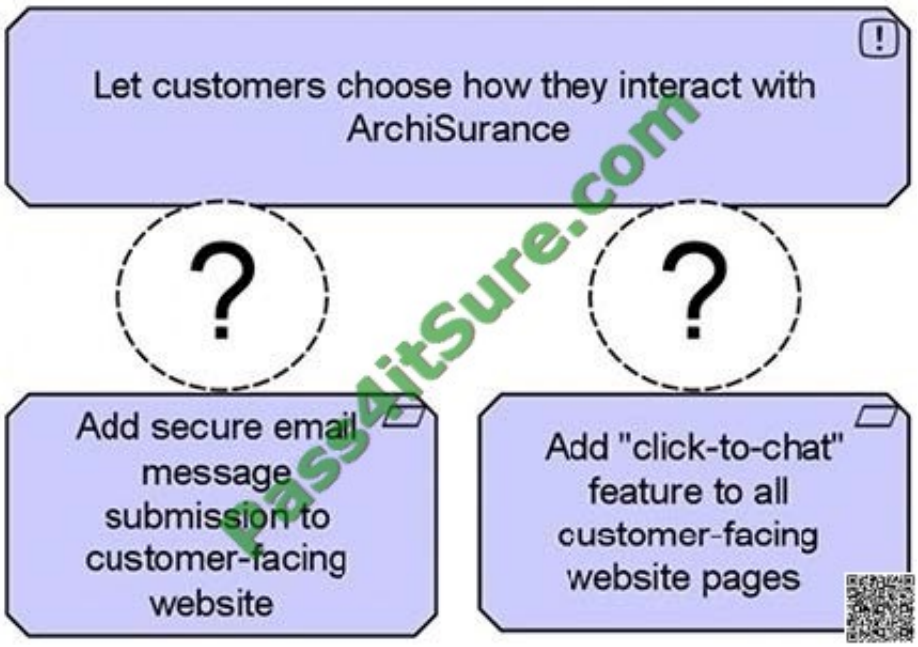

The following diagram uses ArchiMate Motivation Extension concepts. The concepts at the bottom of the diagram fulfill theconcept at the top of the diagram.

What is the correct relationship between the bottom concepts and the top concept to show this situation?

A. access

B. realize

C. specialize

D. aggregate

Correct Answer: B

QUESTION 5

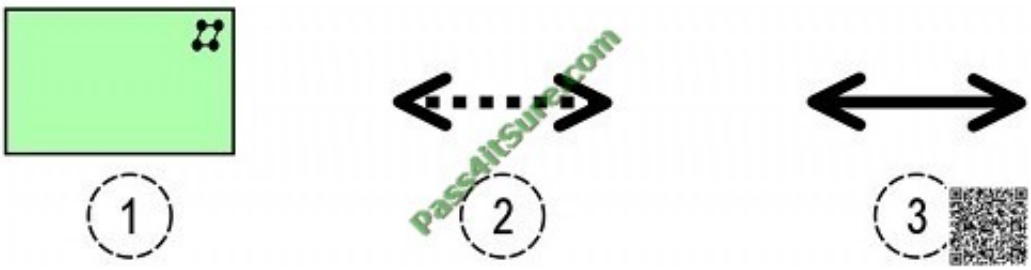

Consider the following three graphical notations:

Which of the three graphical notations represent the concept of a network?

A. Only notation 1 represents the network concept

B. Only notation 2 represents the network concept

C. Notations 1 and 3 represent the network concept

D. All three notations represent the network concept

Correct Answer: C

Latest OG0-021 Dumps OG0-021 Practice Test OG0-021 Study Guide

To Read the Whole Q&As, please purchase the Complete Version from Our website.

Try our product !

100% Guaranteed Success
100% Money Back Guarantee
365 Days Free Update
Instant Download After Purchase
24x7 Customer Support
Average 99.9% Success Rate
More than 800,000 Satisfied Customers Worldwide
Multi-Platform capabilities - Windows, Mac, Android, iPhone, iPod, iPad, Kindle

We provide exam PDF and VCE of Cisco, Microsoft, IBM, CompTIA, Oracle and other IT Certifications.
You can view Vendor list of All Certification Exams offered:

https://www.pass4itsure.com/allproducts

Need Help

Please provide as much detail as possible so we can best assist you.
To update a previously submitted ticket:

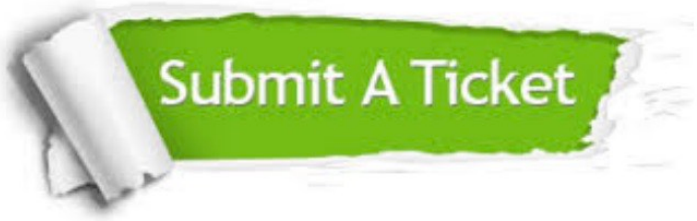

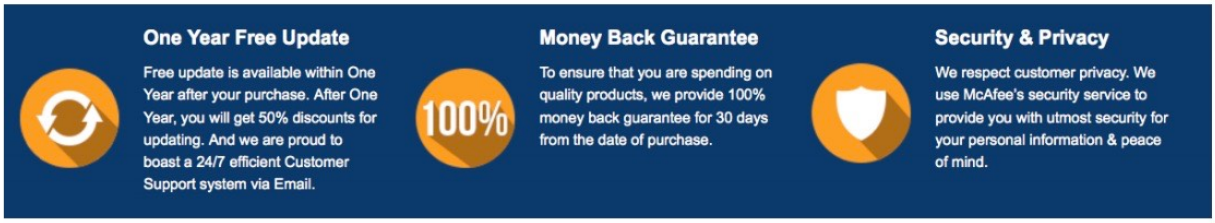

Any charges made through this site will appear as Global Simulators Limited.
All trademarks are the property of their respective owners.
Copyright © pass4itsure, All Rights Reserved.